



# How Much Do the Pancakes Cost?


How much does each pancake cost? Look at the coins and write the total amount in the circle.




A plain pancake is shown. Below it are four 1p coins arranged in two rows of two. To the right is an empty circle for the answer.



A pancake with four strawberry slices is shown. Below it are six 1p coins arranged in two rows of three. To the right is an empty circle for the answer.




A pancake with chocolate sauce and four strawberry slices is shown. Below it are seven 1p coins arranged in two rows (four in the top row, three in the bottom row). To the right is an empty circle for the answer.




A pancake with chocolate sauce, four strawberry slices, and a ball of ice cream is shown. Below it are ten 1p coins arranged in three rows (four in the top row, three in the middle row, three in the bottom row). To the right is an empty circle for the answer.

# How Much Do the Pancakes Cost?


How much does each pancake cost? Look at the coins and write the total amount in the circle.




Four two-pence coins and one empty circle for the answer.



Five two-pence coins and one empty circle for the answer.




Five two-pence coins and one empty circle for the answer.




Seven two-pence coins and one empty circle for the answer.

# How Much Do the Pancakes Cost?


How much does each pancake cost? Look at the coins and write the total amount in the circle.




Below the pancakes are two coins: a silver ten pence coin and a silver five pence coin. To the right is an empty circle for the answer.



Below the pancakes are three coins: a silver ten pence coin, a silver five pence coin, and a brown two pence coin. To the right is an empty circle for the answer.



Below the pancakes are four coins: a silver ten pence coin, a brown two pence coin, a brown one pence coin, and a silver five pence coin. To the right is an empty circle for the answer.



Below the pancakes are two coins: a silver ten pence coin and a silver five pence coin. To the right is an empty circle for the answer.